FHSST Authors

The Free High School Science Texts: Textbooks for High School Students Studying the Sciences Physics Grades 10 - 12

Version 0
November 9, 2008

Copyright 2007 "Free High School Science Texts"
Permission **is** granted to copy, distribute and/or modify this document under the terms of the GNU Free Documentation License, Version 1.2 or any later version published by the Free Software Foundation; with no Invariant Sections, no Front-Cover Texts, and no Back-Cover Texts. A copy of the license is included in the section entitled "GNU Free Documentation License".

STOP!!!!

Did you notice the **FREEDOMS** we've granted you?

Our copyright license is **different!** It grants freedoms rather than just imposing restrictions like all those other textbooks you probably own or use.

- We know people copy textbooks illegally but we would LOVE it if you copied our's - go ahead copy to your hearts content, **legally!**
- Publishers' revenue is generated by controlling the market, we don't want any money, go ahead, distribute our books far and wide - we DARE you!
- Ever wanted to change your textbook? Of course you have! Go ahead, change ours, make your own version, get your friends together, rip it apart and put it back together the way you like it. That's what we really want!
- Copy, modify, adapt, enhance, share, critique, adore, and contextualise. Do it all, do it with your colleagues, your friends, or alone but get involved! Together we can overcome the challenges our complex and diverse country presents.
- So what is the catch? The only thing you can't do is take this book, make a few changes and then tell others that they can't do the same with your changes. It's share and share-alike and we know you'll agree that is only fair.
- These books were written by volunteers who want to help support education, who want the facts to be freely available for teachers to copy, adapt and re-use. Thousands of hours went into making them and they are a gift to everyone in the education community.

FHSST Core Team

Mark Horner ; Samuel Halliday ; Sarah Blyth ; Rory Adams ; Spencer Wheaton

FHSST Editors

Jaynie Padayachee ; Joanne Boulle ; Diana Mulcahy ; Annette Nell ; René Toerien ; Donovan Whitfield

FHSST Contributors

Rory Adams ; Prashant Arora ; Richard Baxter ; Dr. Sarah Blyth ; Sebastian Bodenstein ; Graeme Broster ; Richard Case ; Brett Cocks ; Tim Crombie ; Dr. Anne Dabrowski ; Laura Daniels ; Sean Dobbs ; Fernando Durrell ; Dr. Dan Dwyer ; Frans van Eeden ; Giovanni Franzoni ; Ingrid von Glehn ; Tamara von Glehn ; Lindsay Glesener ; Dr. Vanessa Godfrey ; Dr. Johan Gonzalez ; Hemant Gopal ; Umeshree Govender ; Heather Gray ; Lynn Greeff ; Dr. Tom Gutierrez ; Brooke Haag ; Kate Hadley ; Dr. Sam Halliday ; Asheena Hanuman ; Neil Hart ; Nicholas Hatcher ; Dr. Mark Horner ; Robert Hovden ; Mfandaidza Hove ; Jennifer Hsieh ; Clare Johnson ; Luke Jordan ; Tana Joseph ; Dr. Jennifer Klay ; Lara Kruger ; Sihle Kubheka ; Andrew Kubik ; Dr. Marco van Leeuwen ; Dr. Anton Machacek ; Dr. Komal Maheshwari ; Kosma von Maltitz ; Nicole Masureik ; John Mathew ; JoEllen McBride ; Nikolai Meures ; Riana Meyer ; Jenny Miller ; Abdul Mirza ; Asogan Moodaly ; Jothi Moodley ; Nolene Naidu ; Tyrone Negus ; Thomas O'Donnell ; Dr. Markus Oldenburg ; Dr. Jaynie Padayachee ; Nicolette Pekeur ; Sirika Pillay ; Jacques Plaut ; Andrea Prinsloo ; Joseph Raimondo ; Sanya Rajani ; Prof. Sergey Rakityansky ; Alastair Ramlakan ; Razvan Remsing ; Max Richter ; Sean Riddle ; Evan Robinson ; Dr. Andrew Rose ; Bianca Ruddy ; Katie Russell ; Duncan Scott ; Helen Seals ; Ian Sherratt ; Roger Sieloff ; Bradley Smith ; Greg Solomon ; Mike Stringer ; Shen Tian ; Robert Torregrosa ; Jimmy Tseng ; Helen Waugh ; Dr. Dawn Webber ; Michelle Wen ; Dr. Alexander Wetzler ; Dr. Spencer Wheaton ; Vivian White ; Dr. Gerald Wigger ; Harry Wiggins ; Wendy Williams ; Julie Wilson ; Andrew Wood ; Emma Wormauld ; Sahal Yacoob ; Jean Youssef

Contributors and editors have made a sincere effort to produce an accurate and useful resource. Should you have suggestions, find mistakes or be prepared to donate material for inclusion, please don't hesitate to contact us. We intend to work with all who are willing to help make this a continuously evolving resource!

www.fhsst.org

Contents

I Introduction **1**

1 What is Physics? **3**

II Grade 10 - Physics **5**

2 Units **9**

2.1 Introduction . . . 9
2.2 Unit Systems . . . 9
2.2.1 SI Units . . . 9
2.2.2 The Other Systems of Units . . . 10
2.3 Writing Units as Words or Symbols . . . 10
2.4 Combinations of SI Base Units . . . 12
2.5 Rounding, Scientific Notation and Significant Figures . . . 12
2.5.1 Rounding Off . . . 12
2.5.2 Error Margins . . . 13
2.5.3 Scientific Notation . . . 13
2.5.4 Significant Figures . . . 15
2.6 Prefixes of Base Units . . . 15
2.7 The Importance of Units . . . 17
2.8 How to Change Units . . . 17
2.8.1 Two other useful conversions . . . 19
2.9 A sanity test . . . 19
2.10 Summary . . . 19
2.11 End of Chapter Exercises . . . 21

3 Motion in One Dimension - Grade 10 **23**

3.1 Introduction . . . 23
3.2 Reference Point, Frame of Reference and Position . . . 23
3.2.1 Frames of Reference . . . 23
3.2.2 Position . . . 25
3.3 Displacement and Distance . . . 28
3.3.1 Interpreting Direction . . . 29
3.3.2 Differences between Distance and Displacement . . . 29
3.4 Speed, Average Velocity and Instantaneous Velocity . . . 31

3.4.1 Differences between Speed and Velocity . . . 35
3.5 Acceleration . . . 38
3.6 Description of Motion . . . 39
3.6.1 Stationary Object . . . 40
3.6.2 Motion at Constant Velocity . . . 41
3.6.3 Motion at Constant Acceleration . . . 46
3.7 Summary of Graphs . . . 48
3.8 Worked Examples . . . 49
3.9 Equations of Motion . . . 54
3.9.1 Finding the Equations of Motion . . . 54
3.10 Applications in the Real-World . . . 59
3.11 Summary . . . 61
3.12 End of Chapter Exercises: Motion in One Dimension . . . 62

4 Gravity and Mechanical Energy - Grade 10 67
4.1 Weight . . . 67
4.1.1 Differences between Mass and Weight . . . 68
4.2 Acceleration due to Gravity . . . 69
4.2.1 Gravitational Fields . . . 69
4.2.2 Free fall . . . 69
4.3 Potential Energy . . . 73
4.4 Kinetic Energy . . . 75
4.4.1 Checking units . . . 77
4.5 Mechanical Energy . . . 78
4.5.1 Conservation of Mechanical Energy . . . 78
4.5.2 Using the Law of Conservation of Energy . . . 79
4.6 Energy graphs . . . 82
4.7 Summary . . . 83
4.8 End of Chapter Exercises: Gravity and Mechanical Energy . . . 84

5 Transverse Pulses - Grade 10 87
5.1 Introduction . . . 87
5.2 What is a *medium*? . . . 87
5.3 What is a *pulse*? . . . 87
5.3.1 Pulse Length and Amplitude . . . 88
5.3.2 Pulse Speed . . . 89
5.4 Graphs of Position and Velocity . . . 90
5.4.1 Motion of a Particle of the Medium . . . 90
5.4.2 Motion of the Pulse . . . 92
5.5 Transmission and Reflection of a Pulse at a Boundary . . . 96
5.6 Reflection of a Pulse from Fixed and Free Ends . . . 97
5.6.1 Reflection of a Pulse from a Fixed End . . . 97

5.6.2 Reflection of a Pulse from a Free End . . . 98
5.7 Superposition of Pulses . . . 99
5.8 Exercises - Transverse Pulses . . . 102

6 Transverse Waves - Grade 10 105
6.1 Introduction . . . 105
6.2 What is a *transverse wave*? . . . 105
6.2.1 Peaks and Troughs . . . 106
6.2.2 Amplitude and Wavelength . . . 107
6.2.3 Points in Phase . . . 109
6.2.4 Period and Frequency . . . 110
6.2.5 Speed of a Transverse Wave . . . 111
6.3 Graphs of Particle Motion . . . 115
6.4 Standing Waves and Boundary Conditions . . . 118
6.4.1 Reflection of a Transverse Wave from a Fixed End . . . 118
6.4.2 Reflection of a Transverse Wave from a Free End . . . 118
6.4.3 Standing Waves . . . 118
6.4.4 Nodes and anti-nodes . . . 122
6.4.5 Wavelengths of Standing Waves with Fixed and Free Ends . . . 122
6.4.6 Superposition and Interference . . . 125
6.5 Summary . . . 127
6.6 Exercises . . . 127

7 Geometrical Optics - Grade 10 129
7.1 Introduction . . . 129
7.2 Light Rays . . . 129
7.2.1 Shadows . . . 132
7.2.2 Ray Diagrams . . . 132
7.3 Reflection . . . 132
7.3.1 Terminology . . . 133
7.3.2 Law of Reflection . . . 133
7.3.3 Types of Reflection . . . 135
7.4 Refraction . . . 137
7.4.1 Refractive Index . . . 139
7.4.2 Snell's Law . . . 139
7.4.3 Apparent Depth . . . 143
7.5 Mirrors . . . 146
7.5.1 Image Formation . . . 146
7.5.2 Plane Mirrors . . . 147
7.5.3 Ray Diagrams . . . 148
7.5.4 Spherical Mirrors . . . 150
7.5.5 Concave Mirrors . . . 150

7.5.6 Convex Mirrors . . . 153
7.5.7 Summary of Properties of Mirrors . . . 154
7.5.8 Magnification . . . 154
7.6 Total Internal Reflection and Fibre Optics . . . 156
7.6.1 Total Internal Reflection . . . 156
7.6.2 Fibre Optics . . . 161
7.7 Summary . . . 163
7.8 Exercises . . . 164

8 Magnetism - Grade 10 167
8.1 Introduction . . . 167
8.2 Magnetic fields . . . 167
8.3 Permanent magnets . . . 169
8.3.1 The poles of permanent magnets . . . 169
8.3.2 Magnetic attraction and repulsion . . . 169
8.3.3 Representing magnetic fields . . . 170
8.4 The compass and the earth's magnetic field . . . 173
8.4.1 The earth's magnetic field . . . 175
8.5 Summary . . . 175
8.6 End of chapter exercises . . . 176

9 Electrostatics - Grade 10 177
9.1 Introduction . . . 177
9.2 Two kinds of charge . . . 177
9.3 Unit of charge . . . 177
9.4 Conservation of charge . . . 177
9.5 Force between Charges . . . 178
9.6 Conductors and insulators . . . 181
9.6.1 The electroscope . . . 182
9.7 Attraction between charged and uncharged objects . . . 183
9.7.1 Polarisation of Insulators . . . 183
9.8 Summary . . . 184
9.9 End of chapter exercise . . . 184

10 Electric Circuits - Grade 10 187
10.1 Electric Circuits . . . 187
10.1.1 Closed circuits . . . 187
10.1.2 Representing electric circuits . . . 188
10.2 Potential Difference . . . 192
10.2.1 Potential Difference . . . 192
10.2.2 Potential Difference and Parallel Resistors . . . 193
10.2.3 Potential Difference and Series Resistors . . . 194
10.2.4 Ohm's Law . . . 194

10.2.5 EMF . . . 195
10.3 Current . . . 198
10.3.1 Flow of Charge . . . 198
10.3.2 Current . . . 198
10.3.3 Series Circuits . . . 199
10.3.4 Parallel Circuits . . . 200
10.4 Resistance . . . 202
10.4.1 What causes resistance? . . . 202
10.4.2 Resistors in electric circuits . . . 202
10.5 Instruments to Measure voltage, current and resistance . . . 204
10.5.1 Voltmeter . . . 204
10.5.2 Ammeter . . . 204
10.5.3 Ohmmeter . . . 204
10.5.4 Meters Impact on Circuit . . . 205
10.6 Exercises - Electric circuits . . . 205

III Grade 11 - Physics 209

11 Vectors 211
11.1 Introduction . . . 211
11.2 Scalars and Vectors . . . 211
11.3 Notation . . . 211
11.3.1 Mathematical Representation . . . 212
11.3.2 Graphical Representation . . . 212
11.4 Directions . . . 212
11.4.1 Relative Directions . . . 212
11.4.2 Compass Directions . . . 213
11.4.3 Bearing . . . 213
11.5 Drawing Vectors . . . 214
11.6 Mathematical Properties of Vectors . . . 215
11.6.1 Adding Vectors . . . 215
11.6.2 Subtracting Vectors . . . 217
11.6.3 Scalar Multiplication . . . 218
11.7 Techniques of Vector Addition . . . 218
11.7.1 Graphical Techniques . . . 218
11.7.2 Algebraic Addition and Subtraction of Vectors . . . 223
11.8 Components of Vectors . . . 228
11.8.1 Vector addition using components . . . 231
11.8.2 Summary . . . 235
11.8.3 End of chapter exercises: Vectors . . . 236
11.8.4 End of chapter exercises: Vectors - Long questions . . . 237

12 Force, Momentum and Impulse - Grade 11 **239**
12.1 Introduction . . . 239
12.2 Force . . . 239
12.2.1 What is a *force*? . . . 239
12.2.2 Examples of Forces in Physics . . . 240
12.2.3 Systems and External Forces . . . 241
12.2.4 Force Diagrams . . . 242
12.2.5 Free Body Diagrams . . . 243
12.2.6 Finding the Resultant Force . . . 244
12.2.7 Exercise . . . 246
12.3 Newton's Laws . . . 246
12.3.1 Newton's First Law . . . 247
12.3.2 Newton's Second Law of Motion . . . 249
12.3.3 Exercise . . . 261
12.3.4 Newton's Third Law of Motion . . . 263
12.3.5 Exercise . . . 267
12.3.6 Different types of forces . . . 268
12.3.7 Exercise . . . 275
12.3.8 Forces in equilibrium . . . 276
12.3.9 Exercise . . . 279
12.4 Forces between Masses . . . 282
12.4.1 Newton's Law of Universal Gravitation . . . 282
12.4.2 Comparative Problems . . . 284
12.4.3 Exercise . . . 286
12.5 Momentum and Impulse . . . 287
12.5.1 Vector Nature of Momentum . . . 290
12.5.2 Exercise . . . 291
12.5.3 Change in Momentum . . . 291
12.5.4 Exercise . . . 293
12.5.5 Newton's Second Law revisited . . . 293
12.5.6 Impulse . . . 294
12.5.7 Exercise . . . 296
12.5.8 Conservation of Momentum . . . 297
12.5.9 Physics in Action: Impulse . . . 300
12.5.10 Exercise . . . 301
12.6 Torque and Levers . . . 302
12.6.1 Torque . . . 302
12.6.2 Mechanical Advantage and Levers . . . 305
12.6.3 Classes of levers . . . 307
12.6.4 Exercise . . . 308
12.7 Summary . . . 309
12.8 End of Chapter exercises . . . 310

13 Geometrical Optics - Grade 11 **327**
13.1 Introduction . . . 327
13.2 Lenses . . . 327
13.2.1 Converging Lenses . . . 329
13.2.2 Diverging Lenses . . . 340
13.2.3 Summary of Image Properties . . . 343
13.3 The Human Eye . . . 344
13.3.1 Structure of the Eye . . . 345
13.3.2 Defects of Vision . . . 346
13.4 Gravitational Lenses . . . 347
13.5 Telescopes . . . 347
13.5.1 Refracting Telescopes . . . 347
13.5.2 Reflecting Telescopes . . . 348
13.5.3 Southern African Large Telescope . . . 348
13.6 Microscopes . . . 349
13.7 Summary . . . 351
13.8 Exercises . . . 352

14 Longitudinal Waves - Grade 11 **355**
14.1 Introduction . . . 355
14.2 What is a *longitudinal wave*? . . . 355
14.3 Characteristics of Longitudinal Waves . . . 356
14.3.1 Compression and Rarefaction . . . 356
14.3.2 Wavelength and Amplitude . . . 357
14.3.3 Period and Frequency . . . 357
14.3.4 Speed of a Longitudinal Wave . . . 358
14.4 Graphs of Particle Position, Displacement, Velocity and Acceleration . . . 359
14.5 Sound Waves . . . 360
14.6 Seismic Waves . . . 361
14.7 Summary - Longitudinal Waves . . . 361
14.8 Exercises - Longitudinal Waves . . . 362

15 Sound - Grade 11 **363**
15.1 Introduction . . . 363
15.2 Characteristics of a Sound Wave . . . 363
15.2.1 Pitch . . . 364
15.2.2 Loudness . . . 364
15.2.3 Tone . . . 364
15.3 Speed of Sound . . . 365
15.4 Physics of the Ear and Hearing . . . 365
15.4.1 Intensity of Sound . . . 366
15.5 Ultrasound . . . 367

15.6 SONAR . . . 368
15.6.1 Echolocation . . . 368
15.7 Summary . . . 369
15.8 Exercises . . . 369

16 The Physics of Music - Grade 11 373
16.1 Introduction . . . 373
16.2 Standing Waves in String Instruments . . . 373
16.3 Standing Waves in Wind Instruments . . . 377
16.4 Resonance . . . 382
16.5 Music and Sound Quality . . . 384
16.6 Summary - The Physics of Music . . . 385
16.7 End of Chapter Exercises . . . 386

17 Electrostatics - Grade 11 387
17.1 Introduction . . . 387
17.2 Forces between charges - Coulomb's Law . . . 387
17.3 Electric field around charges . . . 392
17.3.1 Electric field lines . . . 393
17.3.2 Positive charge acting on a test charge . . . 393
17.3.3 Combined charge distributions . . . 394
17.3.4 Parallel plates . . . 397
17.4 Electrical potential energy and potential . . . 400
17.4.1 Electrical potential . . . 400
17.4.2 Real-world application: lightning . . . 402
17.5 Capacitance and the parallel plate capacitor . . . 403
17.5.1 Capacitors and capacitance . . . 403
17.5.2 Dielectrics . . . 404
17.5.3 Physical properties of the capacitor and capacitance . . . 404
17.5.4 Electric field in a capacitor . . . 405
17.6 Capacitor as a circuit device . . . 406
17.6.1 A capacitor in a circuit . . . 406
17.6.2 Real-world applications: capacitors . . . 407
17.7 Summary . . . 407
17.8 Exercises - Electrostatics . . . 407

18 Electromagnetism - Grade 11 413
18.1 Introduction . . . 413
18.2 Magnetic field associated with a current . . . 413
18.2.1 Real-world applications . . . 418
18.3 Current induced by a changing magnetic field . . . 420
18.3.1 Real-life applications . . . 422
18.4 Transformers . . . 423

18.4.1 Real-world applications . . . 425
18.5 Motion of a charged particle in a magnetic field . . . 425
18.5.1 Real-world applications . . . 426
18.6 Summary . . . 427
18.7 End of chapter exercises . . . 427

19 Electric Circuits - Grade 11 429
19.1 Introduction . . . 429
19.2 Ohm's Law . . . 429
19.2.1 Definition of Ohm's Law . . . 429
19.2.2 Ohmic and non-ohmic conductors . . . 431
19.2.3 Using Ohm's Law . . . 432
19.3 Resistance . . . 433
19.3.1 Equivalent resistance . . . 433
19.3.2 Use of Ohm's Law in series and parallel Circuits . . . 438
19.3.3 Batteries and internal resistance . . . 440
19.4 Series and parallel networks of resistors . . . 442
19.5 Wheatstone bridge . . . 445
19.6 Summary . . . 447
19.7 End of chapter exercise . . . 447

20 Electronic Properties of Matter - Grade 11 451
20.1 Introduction . . . 451
20.2 Conduction . . . 451
20.2.1 Metals . . . 453
20.2.2 Insulator . . . 453
20.2.3 Semi-conductors . . . 454
20.3 Intrinsic Properties and Doping . . . 454
20.3.1 Surplus . . . 455
20.3.2 Deficiency . . . 455
20.4 The p-n junction . . . 457
20.4.1 Differences between p- and n-type semi-conductors . . . 457
20.4.2 The p-n Junction . . . 457
20.4.3 Unbiased . . . 457
20.4.4 Forward biased . . . 457
20.4.5 Reverse biased . . . 458
20.4.6 Real-World Applications of Semiconductors . . . 458
20.5 End of Chapter Exercises . . . 459

IV Grade 12 - Physics 461

21 Motion in Two Dimensions - Grade 12 463
21.1 Introduction . . . 463

21.2 Vertical Projectile Motion . . . 463
21.2.1 Motion in a Gravitational Field . . . 463
21.2.2 Equations of Motion . . . 464
21.2.3 Graphs of Vertical Projectile Motion . . . 467
21.3 Conservation of Momentum in Two Dimensions . . . 475
21.4 Types of Collisions . . . 480
21.4.1 Elastic Collisions . . . 480
21.4.2 Inelastic Collisions . . . 485
21.5 Frames of Reference . . . 490
21.5.1 Introduction . . . 490
21.5.2 What is a *frame of reference*? . . . 491
21.5.3 Why are frames of reference important? . . . 491
21.5.4 Relative Velocity . . . 491
21.6 Summary . . . 494
21.7 End of chapter exercises . . . 495

22 Mechanical Properties of Matter - Grade 12 503
22.1 Introduction . . . 503
22.2 Deformation of materials . . . 503
22.2.1 Hooke's Law . . . 503
22.2.2 Deviation from Hooke's Law . . . 506
22.3 Elasticity, plasticity, fracture, creep . . . 508
22.3.1 Elasticity and plasticity . . . 508
22.3.2 Fracture, creep and fatigue . . . 508
22.4 Failure and strength of materials . . . 509
22.4.1 The properties of matter . . . 509
22.4.2 Structure and failure of materials . . . 509
22.4.3 Controlling the properties of materials . . . 509
22.4.4 Steps of Roman Swordsmithing . . . 510
22.5 Summary . . . 511
22.6 End of chapter exercise . . . 511

23 Work, Energy and Power - Grade 12 513
23.1 Introduction . . . 513
23.2 Work . . . 513
23.3 Energy . . . 519
23.3.1 External and Internal Forces . . . 519
23.3.2 Capacity to do Work . . . 520
23.4 Power . . . 525
23.5 Important Equations and Quantities . . . 529
23.6 End of Chapter Exercises . . . 529

24 Doppler Effect - Grade 12 **533**
24.1 Introduction . . . 533
24.2 The Doppler Effect with Sound and Ultrasound . . . 533
24.2.1 Ultrasound and the Doppler Effect . . . 537
24.3 The Doppler Effect with Light . . . 537
24.3.1 The Expanding Universe . . . 538
24.4 Summary . . . 539
24.5 End of Chapter Exercises . . . 539

25 Colour - Grade 12 **541**
25.1 Introduction . . . 541
25.2 Colour and Light . . . 541
25.2.1 Dispersion of white light . . . 544
25.3 Addition and Subtraction of Light . . . 544
25.3.1 Additive Primary Colours . . . 544
25.3.2 Subtractive Primary Colours . . . 545
25.3.3 Complementary Colours . . . 546
25.3.4 Perception of Colour . . . 546
25.3.5 Colours on a Television Screen . . . 547
25.4 Pigments and Paints . . . 548
25.4.1 Colour of opaque objects . . . 548
25.4.2 Colour of transparent objects . . . 548
25.4.3 Pigment primary colours . . . 549
25.5 End of Chapter Exercises . . . 550

26 2D and 3D Wavefronts - Grade 12 **553**
26.1 Introduction . . . 553
26.2 Wavefronts . . . 553
26.3 The Huygens Principle . . . 554
26.4 Interference . . . 556
26.5 Diffraction . . . 557
26.5.1 Diffraction through a Slit . . . 558
26.6 Shock Waves and Sonic Booms . . . 562
26.6.1 Subsonic Flight . . . 563
26.6.2 Supersonic Flight . . . 563
26.6.3 Mach Cone . . . 566
26.7 End of Chapter Exercises . . . 568

27 Wave Nature of Matter - Grade 12 **571**
27.1 Introduction . . . 571
27.2 de Broglie Wavelength . . . 571
27.3 The Electron Microscope . . . 574
27.3.1 Disadvantages of an Electron Microscope . . . 577

27.3.2 Uses of Electron Microscopes . . . 577
27.4 End of Chapter Exercises . . . 578

28 Electrodynamics - Grade 12 579
28.1 Introduction . . . 579
28.2 Electrical machines - generators and motors . . . 579
28.2.1 Electrical generators . . . 580
28.2.2 Electric motors . . . 582
28.2.3 Real-life applications . . . 582
28.2.4 Exercise - generators and motors . . . 584
28.3 Alternating Current . . . 585
28.3.1 Exercise - alternating current . . . 586
28.4 Capacitance and inductance . . . 586
28.4.1 Capacitance . . . 586
28.4.2 Inductance . . . 586
28.4.3 Exercise - capacitance and inductance . . . 588
28.5 Summary . . . 588
28.6 End of chapter exercise . . . 589

29 Electronics - Grade 12 591
29.1 Introduction . . . 591
29.2 Capacitive and Inductive Circuits . . . 591
29.3 Filters and Signal Tuning . . . 596
29.3.1 Capacitors and Inductors as Filters . . . 596
29.3.2 LRC Circuits, Resonance and Signal Tuning . . . 596
29.4 Active Circuit Elements . . . 599
29.4.1 The Diode . . . 599
29.4.2 The Light Emitting Diode (LED) . . . 601
29.4.3 Transistor . . . 603
29.4.4 The Operational Amplifier . . . 607
29.5 The Principles of Digital Electronics . . . 609
29.5.1 Logic Gates . . . 610
29.6 Using and Storing Binary Numbers . . . 616
29.6.1 Binary numbers . . . 616
29.6.2 Counting circuits . . . 617
29.6.3 Storing binary numbers . . . 619

30 EM Radiation 625
30.1 Introduction . . . 625
30.2 Particle/wave nature of electromagnetic radiation . . . 625
30.3 The wave nature of electromagnetic radiation . . . 626
30.4 Electromagnetic spectrum . . . 626
30.5 The particle nature of electromagnetic radiation . . . 629

30.5.1 Exercise - particle nature of EM waves . . . 630
30.6 Penetrating ability of electromagnetic radiation . . . 631
30.6.1 Ultraviolet(UV) radiation and the skin . . . 631
30.6.2 Ultraviolet radiation and the eyes . . . 632
30.6.3 X-rays . . . 632
30.6.4 Gamma-rays . . . 632
30.6.5 Exercise - Penetrating ability of EM radiation . . . 633
30.7 Summary . . . 633
30.8 End of chapter exercise . . . 633

31 Optical Phenomena and Properties of Matter - Grade 12 635
31.1 Introduction . . . 635
31.2 The transmission and scattering of light . . . 635
31.2.1 Energy levels of an electron . . . 635
31.2.2 Interaction of light with metals . . . 636
31.2.3 Why is the sky blue? . . . 637
31.3 The photoelectric effect . . . 638
31.3.1 Applications of the photoelectric effect . . . 640
31.3.2 Real-life applications . . . 642
31.4 Emission and absorption spectra . . . 643
31.4.1 Emission Spectra . . . 643
31.4.2 Absorption spectra . . . 644
31.4.3 Colours and energies of electromagnetic radiation . . . 646
31.4.4 Applications of emission and absorption spectra . . . 648
31.5 Lasers . . . 650
31.5.1 How a laser works . . . 652
31.5.2 A simple laser . . . 654
31.5.3 Laser applications and safety . . . 655
31.6 Summary . . . 656
31.7 End of chapter exercise . . . 657

V Exercises 659

32 Exercises 661

VI Essays 663

Essay 1: Energy and electricity. Why the fuss? 665

33 Essay: How a cell phone works 671

34 Essay: How a Physiotherapist uses the Concept of Levers 673

35 Essay: How a Pilot Uses Vectors 675

A GNU Free Documentation License **677**

Chapter 17

Electrostatics - Grade 11

17.1 Introduction

In Grade 10, you learnt about the force between charges. In this chapter you will learn exactly how to determine this force and about a basic law of electrostatics.

17.2 Forces between charges - Coulomb's Law

Like charges repel each other while opposite charges attract each other. If the charges are at rest then the force between them is known as the **electrostatic force**. The electrostatic force between charges increases when the magnitude of the charges increases or the distance between the charges decreases.
The electrostatic force was first studied in detail by Charles Coulomb around 1784. Through his observations he was able to show that the electrostatic force between two point-like charges is inversely proportional to the square of the distance between the objects. He also discovered that the force is proportional to the product of the charges on the two objects.

$$F \propto \frac{Q_1 Q_2}{r^2},$$

where Q_1 is the charge on the one point-like object, Q_2 is the charge on the second, and r is the distance between the two. The magnitude of the electrostatic force between two point-like charges is given by *Coulomb's Law*.

Definition: Coulomb's Law
Coulomb's Law states that the magnitude of the electrostatic force between two point charges is directly proportional to the magnitudes of each charge and inversely proportional to the square of the distance between the charges.

$$F = k\frac{Q_1 Q_2}{r^2}$$

and the proportionality constant k is called the *electrostatic constant* and has the value:

$$k = 8{,}99 \times 10^9 \mathrm{N} \cdot \mathrm{m}^2 \cdot \mathrm{C}^{-2}.$$

Extension: Similarity of Coulomb's Law to the Newton's Universal Law of Gravitation.

Notice how similar Coulomb's Law is to the form of Newton's Universal Law of Gravitation between two point-like particles:

$$F_G = G\frac{m_1 m_2}{r^2},$$

where m_1 and m_2 are the masses of the two particles, r is the distance between them, and G is the gravitational constant.

Both laws represent the force exerted by particles (masses or charges) on each other that interact by means of a field.

It is very interesting that Coulomb's Law has been shown to be correct no matter how small the distance, nor how large the charge. For example it still applies inside the atom (over distances smaller than $10^{-10}\mathrm{m}$).

Worked Example 110: Coulomb's Law I

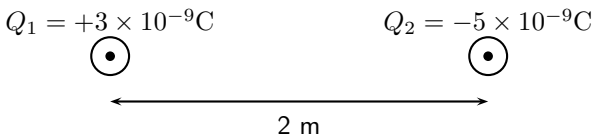

Question: Two point-like charges carrying charges of $+3 \times 10^{-9}\mathrm{C}$ and $-5 \times 10^{-9}\mathrm{C}$ are $2\,\mathrm{m}$ apart. Determine the magnitude of the force between them and state whether it is attractive or repulsive.

Answer

Step 1 : Determine what is required

We are required to find the force between two point charges given the charges and the distance between them.

Step 2 : Determine how to approach the problem

We can use Coulomb's Law to find the force.

$$F = k\frac{Q_1 Q_2}{r^2}$$

Step 3 : Determine what is given

We are given:

- $Q_1 = +3 \times 10^{-9}\mathrm{C}$
- $Q_2 = -5 \times 10^{-9}\mathrm{C}$
- $r = 2\,\mathrm{m}$

We know that $k = 8{,}99 \times 10^9\mathrm{N} \cdot \mathrm{m}^2 \cdot \mathrm{C}^{-2}$.

We can draw a diagram of the situation.

Step 4 : Check units

All quantities are in SI units.

Step 5 : Determine the magnitude of the force

Using Coulomb's Law we have

$$\begin{aligned} F &= k\frac{Q_1 Q_2}{r^2} \\ &= (8{,}99 \times 10^9\mathrm{N} \cdot \mathrm{m}^2/\mathrm{C}^2)\frac{(3 \times 10^{-9}\mathrm{C})(5 \times 10^{-9}\mathrm{C})}{(2\mathrm{m})^2} \\ &= 3{,}37 \times 10^{-8}\mathrm{N} \end{aligned}$$

Thus the *magnitude* of the force is $3{,}37 \times 10^{-8}\mathrm{N}$. However since both point charges have opposite signs, the force will be attractive.

Next is another example that demonstrates the difference in magnitude between the gravitational force and the electrostatic force.

Worked Example 111: Coulomb's Law II

Question: Determine the electrostatic force and gravitational force between two electrons 10^{-10}m apart (i.e. the forces felt inside an atom)

Answer

Step 1 : Determine what is required

We are required to calculate the electrostatic and gravitational forces between two electrons, a given distance apart.

Step 2 : Determine how to approach the problem

We can use:

$$F_e = k\frac{Q_1 Q_2}{r^2}$$

to calculate the electrostatic force and

$$F_g = G\frac{m_1 m_2}{r^2}$$

to calculate the gravitational force.

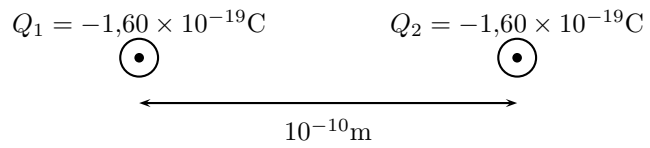

Step 3 : Determine what is given

- $Q_1 = Q_2 = 1{,}6 \times 10^{-19}\ \text{C}$(The charge on an electron)
- $m_1 = m_2 = 9{,}1 \times 10^{-31}\ \text{kg}$(The mass of an electron)
- $r = 1 \times 10^{-10}\text{m}$

We know that:

- $k = 8{,}99 \times 10^{9}\ \text{N} \cdot \text{m}^2 \cdot \text{C}^{-2}$
- $G = 6{,}67 \times 10^{-11}\ \text{N} \cdot \text{m}^2 \cdot \text{kg}^{-2}$

All quantities are in SI units.

We can draw a diagram of the situation.

Step 4 : Calculate the electrostatic force

$$\begin{aligned} F_e &= k\frac{Q_1 Q_2}{r^2} \\ &= (8{,}99 \times 10^{9})\frac{(-1{,}60 \times 10^{-19})(-1{,}60 \times 10^{-19})}{(10^{-10})^2} \\ &= 2{,}30 \times 10^{-8}\ \text{N} \end{aligned}$$

Hence the *magnitude* of the electrostatic force between the electrons is $2{,}30 \times 10^{-8}\text{N}$. Since electrons carry the same charge, the force is repulsive.

Step 5 : Calculate the gravitational force

$$\begin{aligned} F_g &= G\frac{m_1 m_2}{r^2} \\ &= (6{,}67 \times 10^{-11}\text{N} \cdot \text{m}^2/\text{kg}^2)\frac{(9.11 \times 10^{-31}\text{C})(9.11 \times 10^{-31}\text{kg})}{(10^{-10}\text{m})^2} \\ &= 5{,}54 \times 10^{-51}\text{N} \end{aligned}$$

The magnitude of the gravitational force between the electrons is $5{,}54 \times 10^{-51}\text{N}$. This is an attractive force.

Notice that the gravitational force between the electrons is much smaller than the electrostatic force. For this reason, the gravitational force is usually neglected when determining the force between two charged objects.

Important: We can apply Newton's Third Law to charges because, two charges exert forces of equal magnitude on one another in opposite directions.

Important: Coulomb's Law

When substituting into the Coulomb's Law equation, it is not necessary to include the signs of the charges. Instead, select a positive direction. Then forces that tend to move the charge in this direction are added, while forces that act in the opposite direction are subtracted.

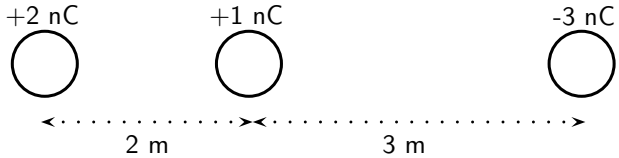

Worked Example 112: Coulomb's Law III

Question: Three point charges are in a straight line. Their charges are $Q_1 = +2 \times 10^{-9}\text{C}$, $Q_2 = +1 \times 10^{-9}\text{C}$ and $Q_3 = -3 \times 10^{-9}\text{C}$. The distance between Q_1 and Q_2 is $2 \times 10^{-2}\text{m}$ and the distance between Q_2 and Q_3 is $4 \times 10^{-2}\text{m}$. What is the net electrostatic force on Q_2 from the other two charges?

Answer

Step 1 : Determine what is required

We are needed to calculate the net force on Q_2. This force is the sum of the two electrostatic forces - the forces between Q_1 on Q_2 and Q_3 on Q_2.

Step 2 : Determine how to approach the problem

- We need to calculate the two electrostatic forces on Q_2, using Coulomb's Law equation.
- We then need to add up the two forces using our rules for adding vector quantities, because force is a vector quantity.

Step 3 : Determine what is given

We are given all the charges and all the distances.

Step 4 : Calculate the forces.

Force of Q_1 on Q_2:

$$\begin{aligned} F &= k\frac{Q_1Q_2}{r^2} \\ &= (8{,}99 \times 10^9)\frac{(2 \times 10^{-9})(1 \times 10^{-9})}{(2 \times 10^{-9})} \\ &= 4{,}5 \times 10^{-5}\text{N} \end{aligned}$$

Force of Q_3 on Q_2:

$$\begin{aligned} F &= k\frac{Q_2Q_3}{r^2} \\ &= (8{,}99 \times 10^9)\frac{(1 \times 10^{-9})(3 \times 10^{-9})}{(4 \times 10^{-9}} \\ &= 1{,}69 \times 10^{-5}\text{N} \end{aligned}$$

Both forces act in the same direction because the force between Q_1 and Q_2 is repulsive (like charges) and the force between Q_2 on Q_3 is attractive (unlike charges).

Therefore,

$$\begin{aligned} F_net &= 4{,}50 \times 10^{-5} + 4{,}50 \times 10^{-5} \\ &= 6{,}19 \times 10^{-5}\text{N} \end{aligned}$$

We mentioned in Chapter 9 that charge placed on a spherical conductor spreads evenly along the surface. As a result, if we are far enough from the charged sphere, electrostatically, it behaves as a point-like charge. Thus we can treat spherical conductors (e.g. metallic balls) as point-like charges, with all the charge acting at the centre.

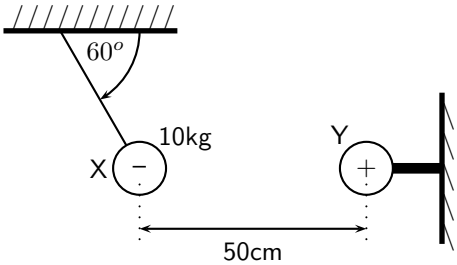

Worked Example 113: Coulomb's Law: challenging question

Question: In the picture below, X is a small negatively charged sphere with a mass of 10kg. It is suspended from the roof by an insulating rope which makes an angle of $60°$ with the roof. Y is a small positively charged sphere which has the same magnitude of charge as X. Y is fixed to the wall by means of an insulating bracket. Assuming the system is in equilibrium, what is the magnitude of the charge on X?

Answer
How are we going to determine the charge on X? Well, if we know the force between X and Y we can use Coulomb's Law to determine their charges as we know the distance between them. So, firstly, we need to determine the magnitude of the electrostatic force between X and Y.
Step 1 :
Is everything in S.I. units? The distance between X and Y is $50\text{cm} = 0{,}5\text{m}$, and the mass of X is 10kg.

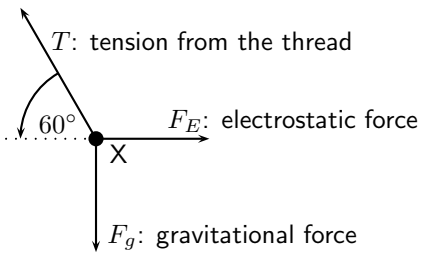

Step 2 : Draw a force diagram
Draw the forces on X (with directions) and label.

Step 3 : Calculate the magnitude of the electrostatic force, F_E
Since nothing is moving (system is in equilibrium) the vertical and horizontal components of the forces must cancel. Thus

$$F_E = T\cos(60°); \qquad F_g = T\sin(60°).$$

The only force we know is the gravitational force $F_g = mg$. Now we can calculate the magnitude of T from above:

$$T = \frac{F_g}{\sin(60°)} = \frac{(10)(10)}{\sin(60°)} = 115{,}5\text{N}.$$

Which means that F_E is:

$$F_E = T\cos(60°) = 115{,}5 \cdot \cos(60°) = 57{,}75\text{N}$$

Step 4 :
Now that we know the magnitude of the electrostatic force between X and Y, we can calculate their charges using Coulomb's Law. Don't forget that the magnitudes of the charges on X and Y are the same: $Q_\text{X} = Q_\text{Y}$. The magnitude of the electrostatic force is

$$\begin{aligned} F_E &= k\frac{Q_\text{X}Q_\text{Y}}{r^2} = k\frac{Q_\text{X}^2}{r^2} \\ Q_\text{X} &= \sqrt{\frac{F_E r^2}{k}} \\ &= \sqrt{\frac{(57.75)(0.5)^2}{8.99 \times 10^9}} \\ &= 5.66 \times 10^{-5}\text{C} \end{aligned}$$

Thus the charge on X is $-5.66 \times 10^{-5}\text{C}$.

Exercise: Electrostatic forces

1. Calculate the electrostatic force between two charges of $+6\text{nC}$ and $+1\text{nC}$ if they are separated by a distance of 2mm.
2. Calculate the distance between two charges of $+4\text{nC}$ and -3nC if the electrostaticforce between them is $0{,}005\text{N}$.
3. Calculate the charge on two identical spheres that are similiarly charged if they are separated by 20cm and the electrostatic force between them is $0{,}06\text{N}$.

17.3 Electric field around charges

We have learnt that objects that carry charge feel forces from all other charged objects. It is useful to determine what the effect of a charge would be at every point surrounding it. To do this we need some sort of reference. We know that the force that one charge feels due to another depends on both charges (Q_1 and Q_2). How then can we talk about forces if we only have one charge? The solution to this dilemma is to introduce a *test charge*. We then determine the force that would be exerted on it if we placed it at a certain location. If we do this for every point surrounding a charge we know what would happen if we put a test charge at any location.
This map of what would happen at any point we call an electric field map. It is a map of the electric field *due to* a charge. It tells us how large the force on a test charge would be and in what direction the force would be. Our map consists of the lines that tell us how the test charge would move if it were placed there.

Definition: Electric field
An electric field as a region of space in which an electric charge experiences a force. The direction of the electric field at a point is the direction that a positive test charge would move if placed at that point.

17.3.1 Electric field lines

The maps depend very much on the charge or charges that the map is being made for. We will start off with the simplest possible case. Take a single positive charge with no other charges around it. First, we will look at what effects it would have on a test charge at a number of points.
Electric field lines, like the magnetic field lines that were studied in Grade 10, are a way of representing the electric field at a point.

- Arrows on the field lines indicate the direction of the field, i.e. the direction a positive test charge would move.
- Electric field lines therefore point away from positive charges and towards negative charges.
- Field lines are drawn closer together where the field is stronger.

17.3.2 Positive charge acting on a test charge

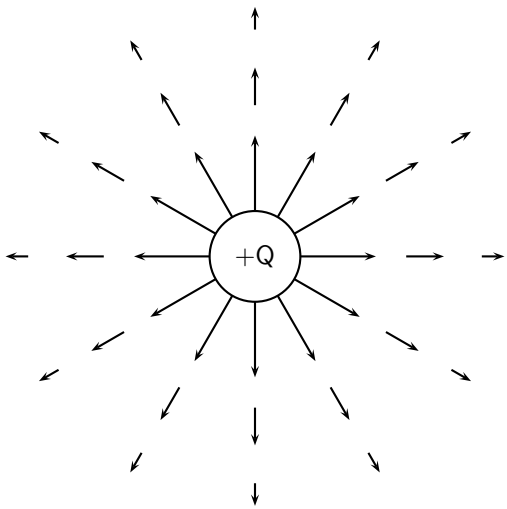

At each point we calculate the force on a test charge, q, and represent this force by a vector.

We can see that at every point the positive test charge, q, would experience a force pushing it away from the charge, Q. This is because both charges are positive and so they repel. Also notice that at points further away the vectors are shorter. That is because the force is smaller if you are further away.

Negative charge acting on a test charge

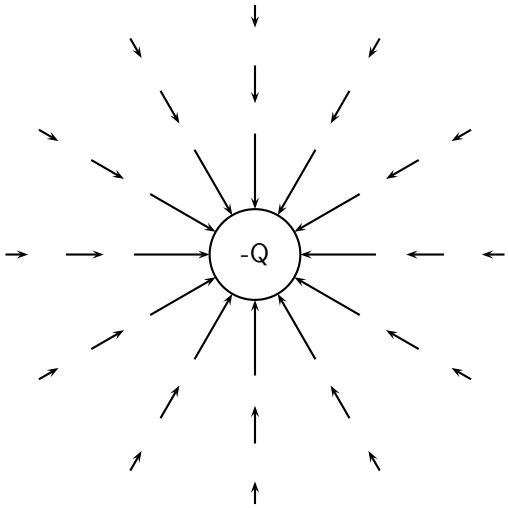

If the charge were negative we would have the following result.

Notice that it is **almost** identical to the positive charge case. This is important – the arrows are the same length because the magnitude of the charge is the same and so is the magnitude of the test charge. Thus the **magnitude** (size) of the force is the same. The arrows point in the opposite direction because the charges now have opposite sign and so the test charge is **attracted** to the charge. Now, to make things simpler, we draw continuous lines showing the path that the test charge would travel. This means we don't have to work out the magnitude of the force at many different points.

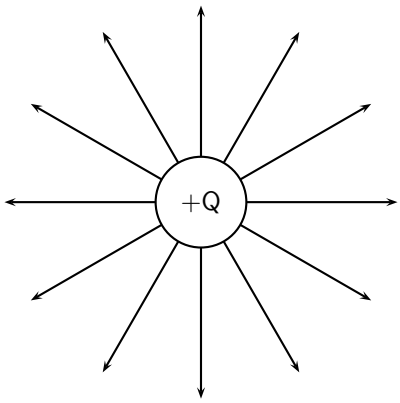

Electric field map due to a positive charge

Some important points to remember about electric fields:

- There is an electric field at **every point** in space surrounding a charge.
- Field lines are merely a **representation** – they are not real. When we draw them, we just pick convenient places to indicate the field in space.
- Field lines always start at a **right-angle** (90°) to the charged object causing the field.
- Field lines **never** cross.

17.3.3 Combined charge distributions

We will now look at the field of a positive charge and a negative charge placed next to each other. The net resulting field would be the addition of the fields from each of the charges. To start off with let us sketch the field maps for each of the charges separately.

Electric field of a negative and a positive charge in isolation

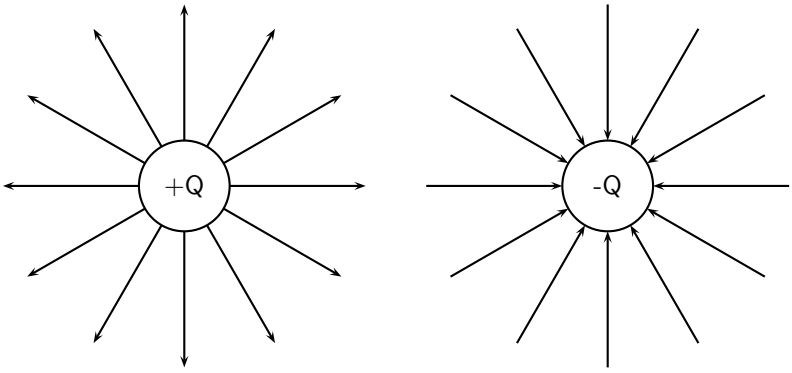

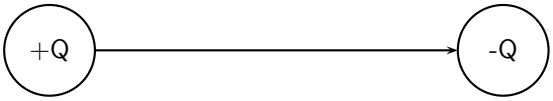

Notice that a test charge starting off directly between the two would be pushed away from the positive charge and pulled towards the negative charge in a straight line. The path it would follow would be a straight line between the charges.

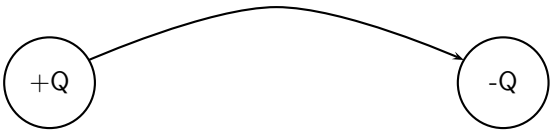

Now let's consider a test charge starting off a bit higher than directly between the charges. If it starts closer to the positive charge the force it feels from the positive charge is greater, but the negative charge also attracts it, so it would move away from the positive charge with a tiny force attracting it towards the negative charge. As it gets further from the positive charge the force from the negative and positive charges change and they are equal in magnitude at equal distances from the charges. After that point the negative charge starts to exert a stronger force on the test charge. This means that the test charge moves towards the negative charge with only a small force away from the positive charge.

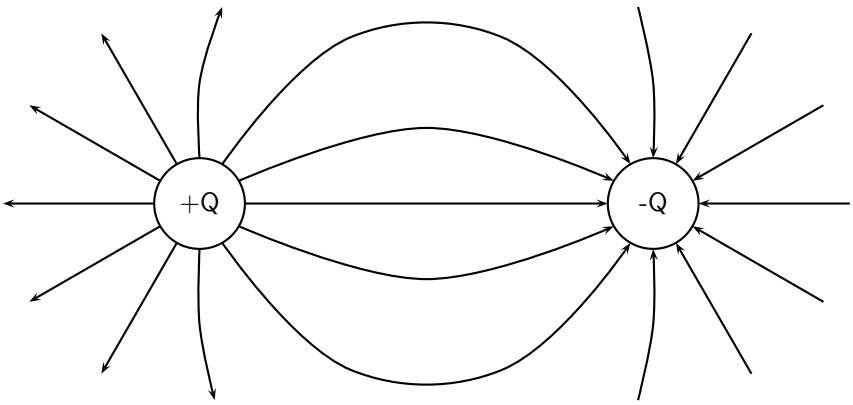

Now we can fill in the other lines quite easily using the same ideas. The resulting field map is:

Two like charges : both positive

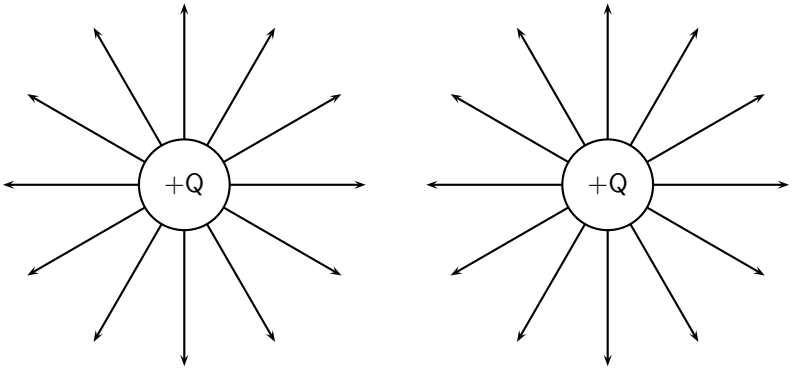

For the case of two positive charges things look a little different. We can't just turn the arrows around the way we did before. In this case the test charge is repelled by both charges. This tells us that a test charge will never cross half way because the force of repulsion from both charges will be equal in magnitude.

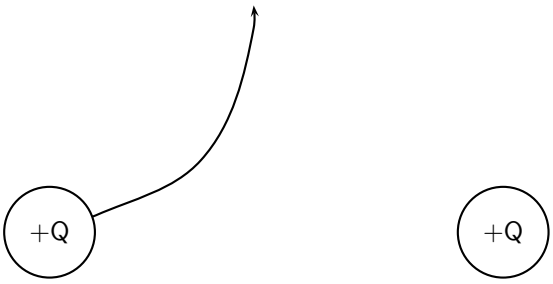

The field directly between the charges cancels out in the middle. The force has equal magnitude and opposite direction. Interesting things happen when we look at test charges that are not on a line directly between the two.

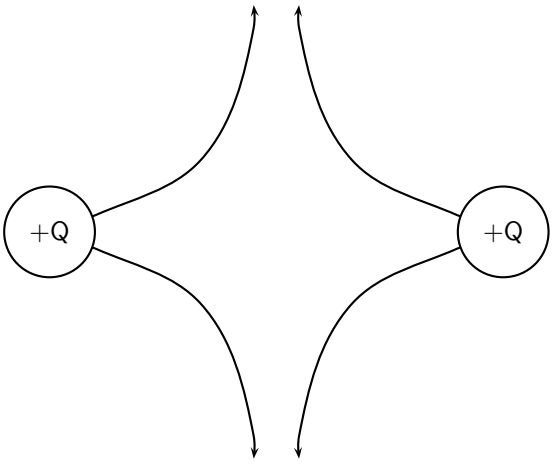

We know that a charge the same distance below the middle will experience a force along a reflected line, because the problem is symmetric (i.e. if we flipped vertically it would look the same). This is also true in the horizontal direction. So we use this fact to easily draw in the next four lines.

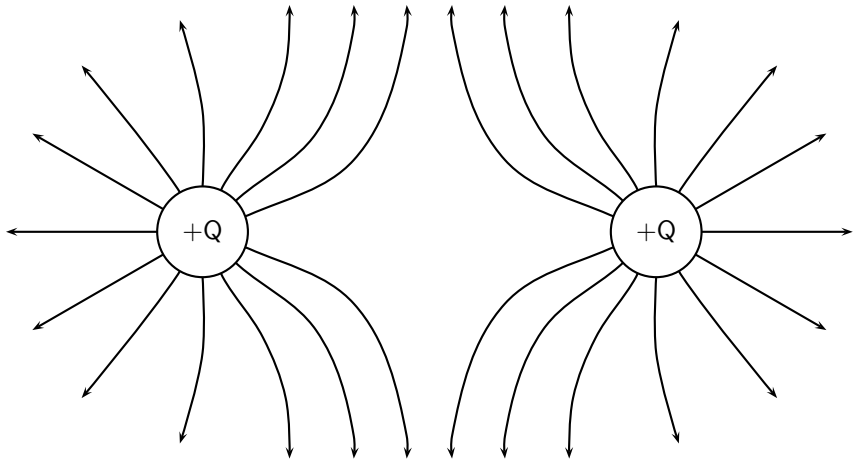

Working through a number of possible starting points for the test charge we can show the electric field map to be:

Two like charges : both negative

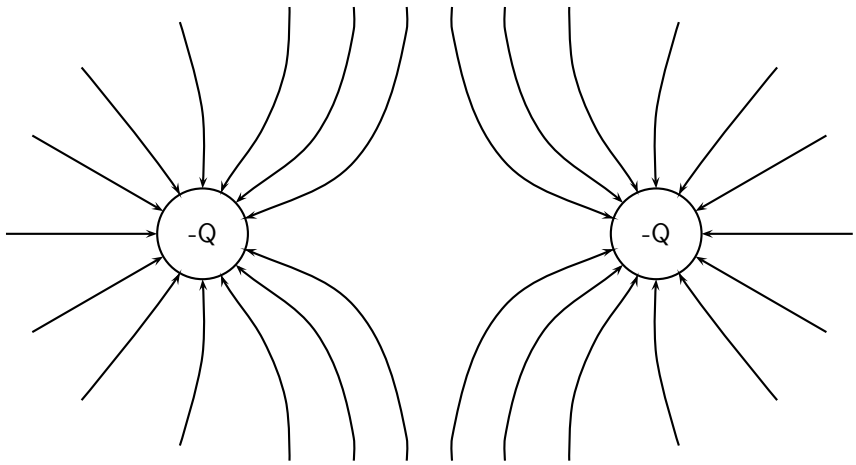

We can use the fact that the direction of the force is reversed for a test charge if you change the sign of the charge that is influencing it. If we change to the case where both charges are negative we get the following result:

17.3.4 Parallel plates

One very important example of electric fields which is used extensively is the electric field between two charged parallel plates. In this situation the electric field is constant. This is used for many practical purposes and later we will explain how Millikan used it to measure the charge on the electron.

Field map for oppositely charged parallel plates

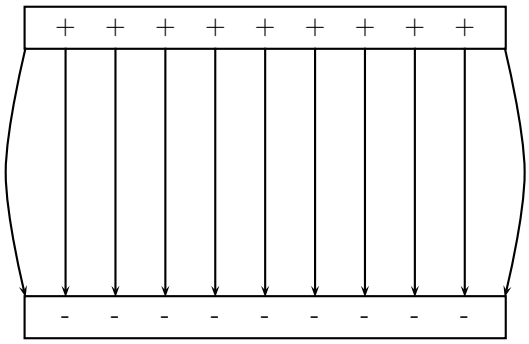

This means that the force that a test charge would feel at any point between the plates would be identical in magnitude and direction. The fields on the edges exhibit fringe effects, *i.e. they bulge outwards*. This is because a test charge placed here would feel the effects of charges only on one side (either left or right depending on which side it is placed). Test charges placed in the middle experience the effects of charges on both sides so they balance the components in the horizontal direction. This is clearly not the case on the edges.

Strength of an electric field

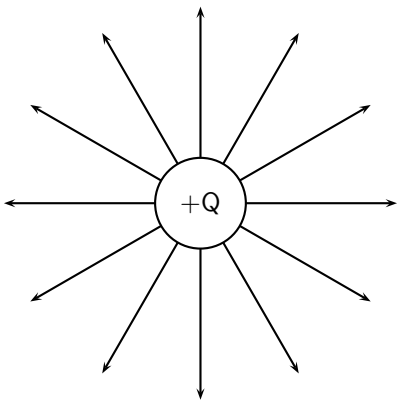

When we started making field maps we drew arrows to indicate the strength of the field and the direction. When we moved to lines you might have asked "Did we forget about the field strength?". We did not. Consider the case for a single positive charge again:

Notice that as you move further away from the charge the field lines become more spread out. In field map diagrams the closer field lines are together the stronger the field. Therefore, the electric field is stronger closer to the charge (the electric field lines are closer together) and weaker further from the charge (the electric field lines are further apart).
The magnitude of the electric field at a point as the force per unit charge. Therefore,

$$E = \frac{F}{q}$$

E and F are vectors. From this we see that the force on a charge q is simply:

$$F = E \cdot q$$

The force between two electric charges is given by:

$$F = k\frac{Qq}{r^2}.$$

(if we make the one charge Q and the other q.) Therefore, the electric field can be written as:

$$E = k\frac{Q}{r^2}$$

The electric field is the force per unit of charge and hence has units of newtons per coulomb.

As with Coulomb's law calculations, do not substitute the sign of the charge into the equation for electric field. Instead, choose a positive direction, and then either add or subtract the contribution to the electric field due to each charge depending upon whether it points in the positive or negative direction, respectively.

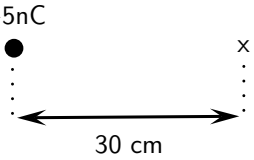

Worked Example 114: Electric field 1

Question: Calculate the electric field strength $30/rmcm$ from a $5/rmnC$ charge.

Answer

Step 1 : Determine what is required

We need to calculate the electric field a distance from a given charge.

Step 2 : Determine what is given

We are given the magnitude of the charge and the distance from the charge.

Step 3 : Determine how to approach the problem

We will use the equation:

$$E = k\frac{Q}{r^2}.$$

Step 4 : Solve the problem

$$\begin{aligned} E &= k\frac{Q}{r^2} \\ &= \frac{(8.99 \times 10^9)(5 \times 10^{-9})}{(0{,}3)^2} \\ &= 4{,}99 \times 102\text{N.C}^{-1} \end{aligned}$$

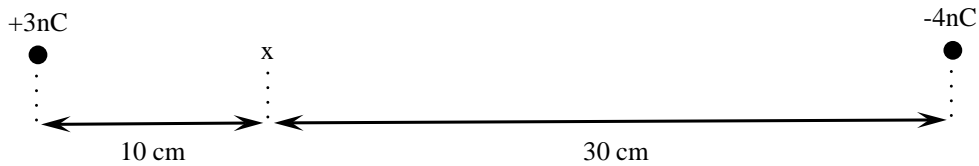

Worked Example 115: Electric field 2

Question: Two charges of $Q_1 = +3/rmnC$ and $Q_2 = -4/rmnC$ are separated by a distance of $50/rmcm$. What is the electric field strength at a point that is $20/rmcm$ from Q_1 and $50/rmcm$ from Q_2? The point lies beween Q_1 and Q_2.

Answer

Step 1 : Determine what is required

We need to calculate the electric field a distance from two given charges.

Step 2 : Determine what is given

We are given the magnitude of the charges and the distances from the charges.

Step 3 : Determine how to approach the problem

We will use the equation:

$$E = k\frac{Q}{r^2}.$$

We need to work out the electric field for each charge separately and then add them to get the resultant field.

Step 4 : Solve the problem

We first solve for Q_1:

$$\begin{aligned} E &= k\frac{Q}{r^2} \\ &= \frac{(8.99 \times 10^9)(3 \times 10^{-9})}{(0{,}2)^2} \\ &= 6{,}74 \times 102\text{N.C}^{-1} \end{aligned}$$

Then for Q_2:

$$\begin{aligned} E &= k\frac{Q}{r^2} \\ &= \frac{(8.99 \times 10^9)(4 \times 10^{-9})}{(0{,}3)^2} \\ &= 2{,}70 \times 102\text{N.C}^{-1} \end{aligned}$$

We need to add the two electric field beacuse both are in the same direction. The field is away from Q_1 and towards Q_2. Therefore,
$E_total = 6{,}74 \times 102 + 2{,}70 \times 102 = 9{,}44 \times 102\text{N.C}^{-1}$

17.4 Electrical potential energy and potential

The *electrical potential energy* of a charge is the energy it has because of its position relative to other charges that it interacts with. The potential energy of a charge Q_1 relative to a charge Q_2 a distance r away is calculated by:

$$U = \frac{kQ_1Q_2}{r}$$

Worked Example 116: Electrical potential energy 1

Question: What is the electric potential energy of a 7nC charge that is 2 cm from a 20nC?
Answer
Step 1 : Determine what is required
We need to calculate the electric potential energy (U).
Step 2 : Determine what is given
We are given both charges and the distance between them.
Step 3 : Determine how to approach the problem
We will use the equation:

$$U = \frac{kQ_1Q_2}{r}$$

Step 4 : Solve the problem

$$\begin{aligned} U &= \frac{kQ_1Q_2}{r} \\ &= \frac{(8.99 \times 10^9)(7 \times 10^{-9})(20 \times 10^{-9})}{(0{,}02)} \\ &= 6{,}29 \times 10{-}5\text{J} \end{aligned}$$

17.4.1 Electrical potential

The electric potential at a point is the electrical potential energy per unit charge, i.e. the potential energy a positive test charge would have if it were placed at that point.

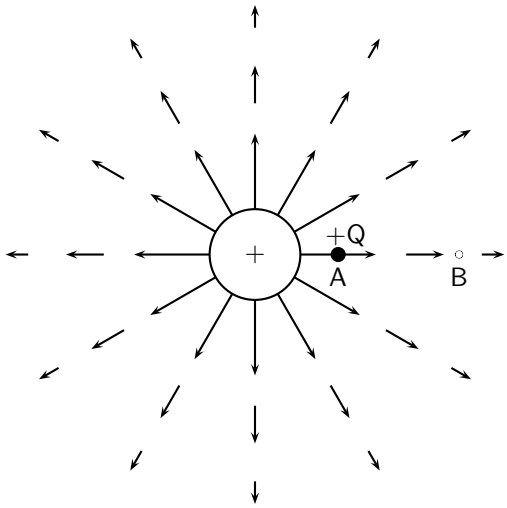

Consider a positive test charge $+Q$ placed at A in the electric field of another positive point charge.

The test charge moves towards B under the influence of the electric field of the other charge. In the process the test charge loses electrical potential energy and gains kinetic energy. Thus, at A, the test charge has more potential energy than at B – **A is said to have a higher electrical potential than B**.
The potential energy of a charge at a point in a field is defined as the work required to move that charge from infinity to that point.

Definition: Potential difference
The **potential difference between two points** in an electric field is defined as the **work required to move a unit positive test charge from the point of lower potential to that of higher potential**.

If an amount of work W is required to move a charge Q from one point to another, then the potential difference between the two points is given by,

$$V = \frac{W}{Q} \qquad \text{unit : J.C}^{-1} \text{ or V (the volt)}$$

From this equation we can define the volt.

Definition: The Volt
One volt is the potential difference between two points in an electric field if one joule of work is done in moving one coulomb of charge from the one point to the other.

Worked Example 117: Potential difference

Question: What is the potential difference between two point in an electric field if it takes 600J of energy to move a charge of 2C between these two points.
Answer
Step 5 : Determine what is required
We need to calculate the potential difference (V) between two points in an electric field.
Step 6 : Determine what is given
We are given both the charges and the energy or work done to move the charge between the two points.
Step 7 : Determine how to approach the problem

We will use the equation:

$$V = \frac{W}{Q}$$

Step 8 : Solve the problem

$$\begin{aligned} V &= \frac{W}{Q} \\ &= \frac{600}{2} \\ &= 300\text{V} \end{aligned}$$

17.4.2 Real-world application: lightning

Lightning is an atmospheric discharge of electricity, usually, but not always, during a rain storm. An understanding of lightning is important for power transmission lines as engineers who need to know about lightning in order to adequately protect lines and equipment.

Extension: Formation of lightning

1. **Charge separation**
   The first process in the generation of lightning is charge separation. The mechanism by which charge separation happens is still the subject of research. One theory is that opposite charges are driven apart and energy is stored in the electric field between them. Cloud electrification appears to require strong updrafts which carry water droplets upward, supercooling them to -10 to -20 ^{o}C. These collide with ice crystals to form a soft ice-water mixture called graupel. The collisions result in a slight positive charge being transferred to ice crystals, and a slight negative charge to the graupel. Updrafts drive lighter ice crystals upwards, causing the cloud top to accumulate increasing positive charge. The heavier negatively charged graupel falls towards the middle and lower portions of the cloud, building up an increasing negative charge. Charge separation and accumulation continue until the electrical potential becomes sufficient to initiate lightning discharges, which occurs when the gathering of positive and negative charges forms a sufficiently strong electric field.
2. **Leader formation**
   As a thundercloud moves over the Earth's surface, an equal but opposite charge is induced in the Earth below, and the induced ground charge follows the movement of the cloud. An initial bipolar discharge, or path of ionized air, starts from a negatively charged mixed water and ice region in the thundercloud. The discharge ionized channels are called leaders. The negative charged leaders, called a "stepped leader", proceed generally downward in a number of quick jumps, each up to 50 metres long. Along the way, the stepped leader may branch into a number of paths as it continues to descend. The progression of stepped leaders takes a comparatively long time (hundreds of milliseconds) to approach the ground. This initial phase involves a relatively small electric current (tens or hundreds of amperes), and the leader is almost invisible compared to the subsequent lightning channel. When a step leader approaches the ground, the presence of opposite charges on the ground enhances the electric field. The electric field is highest on trees and tall buildings. If the electric field is strong enough, a conductive discharge (called a positive streamer) can develop from these points. As the field increases, the positive streamer may evolve into a hotter, higher current leader which eventually connects to the descending stepped leader from the cloud. It is also possible for many streamers to develop from many different

objects simultaneously, with only one connecting with the leader and forming the main discharge path. Photographs have been taken on which non-connected streamers are clearly visible. When the two leaders meet, the electric current greatly increases. The region of high current propagates back up the positive stepped leader into the cloud with a "return stroke" that is the most luminous part of the lightning discharge.

3. **Discharge** When the electric field becomes strong enough, an electrical discharge (the bolt of lightning) occurs within clouds or between clouds and the ground. During the strike, successive portions of air become a conductive discharge channel as the electrons and positive ions of air molecules are pulled away from each other and forced to flow in opposite directions. The electrical discharge rapidly superheats the discharge channel, causing the air to expand rapidly and produce a shock wave heard as thunder. The rolling and gradually dissipating rumble of thunder is caused by the time delay of sound coming from different portions of a long stroke.

Important: Estimating distance of a lightning strike

The flash of a lightning strike and resulting thunder occur at roughly the same time. But light travels at 300 000 kilometres in a second, almost a million times the speed of sound. Sound travels at the slower speed of 330 m/s in the same time, so the flash of lightning is seen before thunder is heard. By counting the seconds between the flash and the thunder and dividing by 3, you can estimate your distance from the strike and initially the actual storm cell (in kilometres).

17.5 Capacitance and the parallel plate capacitor

17.5.1 Capacitors and capacitance

A parallel plate capacitor is a device that consists of two oppositely charged conducting plates separated by a small distance, which stores charge. When voltage is applied to the capacitor, electric charge of equal magnitude, but opposite polarity, build up on each plate.

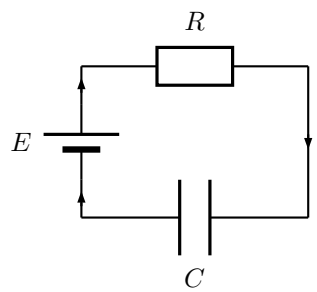

Figure 17.1: A capacitor (C) connected in series with a resistor (R) and an energy source (E).

Definition: Capacitance
Capacitance is the charge stored per volt and is measured in farad (F)

Mathematically, capacitance is the ratio of the charge on a single plate to the voltage across the plates of the capacitor:

$$C = \frac{Q}{V}.$$

Capacitance is measured in farads (F). Since capacitance is defined as $C = \frac{Q}{V}$, the units are in terms of charge over potential difference. The unit of charge is the coulomb and the unit of the potential difference is the volt. One farad is therefore the capacitance if one coulomb of charge was stored on a capacitor for every volt applied.
1 C of charge is a very large amount of charge. So, for a small amount of voltage applied, a 1 F capacitor can store a enormous amount of charge. Therefore, capacitors are often denoted in terms of microfarads (1×10^{-6}), nanofarads (1×10^{-9}), or picofarads (1×10^{-12}).

Important: Q is the magnitude of the charge stored on either plate, not on both plates added together. Since one plate stores positive charge and the other stores negative charge, the total charge on the two plates is zero.

Worked Example 118: Capacitance

Question: Suppose that a 5 V battery is connected in a circuit to a 5 pF capacitor. After the battery has been connected for a long time, what is the charge stored on each of the plates?
Answer
To begin remember that after a voltage has been applied for a long time the capacitor is fully charged. The relation between voltage and the maximum charge of a capacitor is found in equation **??**.

$$CV = Q$$

Inserting the given values of $C = 5\text{F}$ and $V = 5\text{V}$, we find that:

$$\begin{aligned} Q &= CV \\ &= (5 \times 10^{-12}F)(5V) \\ &= 2{,}5 \times 10^{-11}C \end{aligned}$$

17.5.2 Dielectrics

The electric field between the plates of a capacitor is affected by the substance between them. The substance between the plates is called a dielectric. Common substances used as dielectrics are mica, perspex, air, paper and glass.
When a dielectric is inserted between the plates of a parallel plate capacitor the dielectric becomes polarised so an electric field is induced in the dielectric that opposes the field between the plates. When the two electric fields are superposed, the new field between the plates becomes smaller. Thus the voltage between the plates decreases so the capacitance increases. In every capacitor, the dielectric keeps the charge on one plate from travelling to the other plate. However, each capacitor is different in how much charge it allows to build up on the electrodes per voltage applied. When scientists started studying capacitors they discovered the property that the voltage applied to the capacitor was proportional to the maximum charge that would accumulate on the electrodes. The constant that made this relation into an equation was called the capacitance, C. The capacitance was different for different capacitors. But, it stayed constant no matter how much voltage was applied. So, it predicts how much charge will be stored on a capacitor when different voltages are applied.

17.5.3 Physical properties of the capacitor and capacitance

The capacitance of a capacitor is proportional to the surface area of the conducting plate and inversely proportional to the distance between the plates. It is also proportional to the

permittivity of the *dielectric*. The dielectric is the non-conducting substance that separates the plates. As mentioned before, dielectrics can be air, paper, mica, perspex or glass.
The capacitance of a parallel-plate capacitor is given by:

$$C = \epsilon_0 \frac{A}{d}$$

where ϵ_0 is the permittivity of air, A is the area of the plates and d is the distance between the plates.

Worked Example 119: Capacitance

Question: What is the capacitance of a capacitor in which the dielectric is air, the area of the plates is $0{,}001\mathrm{m}^2$ and the distance between the plates is $0{,}02\mathrm{m}$?
Answer
Step 1 : Determine what is required
We need to determine the capacitance of the capacitor.
Step 2 : Determine how to approach the problem
We can use the formula:

$$C = \epsilon_0 \frac{A}{d}$$

Step 3 : Determine what is given.
We are given the area of the plates, the distance between the plates and that the dielectric is air.
Step 4 : Determine the capacitance

$$\begin{aligned} C &= \epsilon_0 \frac{A}{d} && (17.1) \\ &= \frac{(8{,}9 \times 10{-}12)(0{,}001)}{0{,}02} && (17.2) \\ &= 4{,}45 \times 10{-}13\mathrm{F} && (17.3) \end{aligned}$$

17.5.4 Electric field in a capacitor

The electric field strength between the plates of a capacitor can be calculated using the formula:
$E = \frac{V}{d}$ where E is the electric field in $\mathrm{J.C}^{-1}$, V is the potential difference in V and d is the distance between the plates in m.

Worked Example 120: Electric field in a capacitor

Question: What is the strength of the electric field in a capacitor which has a potential difference of $300\mathrm{V}$ between its parallel plates that are $0{,}02\mathrm{m}$ apart?
Answer
Step 1 : Determine what is required
We need to determine the electric field between the plates of the capacitor.
Step 2 : Determine how to approach the problem
We can use the formula:
$E = \frac{V}{d}$
Step 3 : Determine what is given.
We are given the potential difference and the distance between the plates.
Step 4 : Determine the electric field

$$E = \frac{V}{d} \quad (17.4)$$
$$= \frac{300}{0{,}02} \quad (17.5)$$
$$= 1{,}50 \times 104\text{J.C}^{-1} \quad (17.6)$$
$$(17.7)$$

Exercise: Capacitance and the parallel plate capacitor

1. Determine the capacitance of a capacitor which stores $9 \times 10^{-9}\text{C}$ when a potential difference of 12 V is applied to it.
2. What charge will be stored on a $5\mu\text{F}$ capacitor if a potential difference of 6V is maintained between its plates?
3. What is the capacitance of a capacitor that uses air as its dielectric if it has an area of $0{,}004\text{m}^2$ and a distance of $0{,}03\text{m}$ between its plates?
4. What is the strength of the electric field between the plates of a charged capacitor if the plates are 2mm apart and have a potential difference of 200V across them?

17.6 Capacitor as a circuit device

17.6.1 A capacitor in a circuit

When a capacitor is connected in a DC circuit, current will flow until the capacitor is fully charged. After that, no further current will flow. If the charged capacitor is connected to another circuit with no source of emf in it, the capacitor will discharge through the circuit, creating a potential difference for a short time. This is useful, for example, in a camera flash. Initially, the electrodes have no net charge. A voltage source is applied to charge a capacitor. The voltage source creates an electric field, causing the electrons to move. The charges move around the circuit stopping at the left electrode. Here they are unable to travel across the dielectric, since electrons cannot travel through an insulator. The charge begins to accumulate, and an electric field forms pointing from the left electrode to the right electrode. This is the opposite direction of the electric field created by the voltage source. When this electric field is equal to the electric field created by the voltage source, the electrons stop moving. The capacitor is then fully charged, with a positive charge on the left electrode and a negative charge on the right electrode.
If the voltage is removed, the capacitor will discharge. The electrons begin to move because in the absence of the voltage source, there is now a net electric field. This field is due to the imbalance of charge on the electrodes–the field across the dielectric. Just as the electrons flowed to the positive electrode when the capacitor was being charged, during discharge, the electrons flow to negative electrode. The charges cancel, and there is no longer an electric field across the dielectric.

17.6.2 Real-world applications: capacitors

Capacitors are used in many different types of circuitry. In car speakers, capacitors are often used to aid the power supply when the speaker require more power than the car battery can provide. Capacitors are also used to in processing electronic signals in circuits, such as smoothing voltage spikes due to inconsistent voltage sources. This is important for protecting sensitive electronic compoments in a circuit.

17.7 Summary

1. Objects can be **positively**, **negatively** charged or **neutral**.
2. Charged objects feel a force with a magnitude:

$$F = k\frac{Q_1 Q_2}{r^2}$$

3. The force is attractive for unlike charges and repulsive for like charges.
4. A test charge is $+1\mathrm{C}$
5. Electric fields start on positive charges and end on negative charges
6. The electric field is constant between equally charged parallel plates
7. A charge in an electric field, just like a mass under gravity, has potential energy which is related to the work to move it.
8. A capacitor is a device that stores charge in a circuit.

17.8 Exercises - Electrostatics

1. Two charges of $+3\mathrm{nC}$ and $-5\mathrm{nC}$ are separated by a distance of $40\mathrm{cm}$. What is the electrostatic force between the two charges?
2. Two insulated metal spheres carrying charges of $+6\mathrm{nC}$ and $-10\mathrm{nC}$ are separated by a distance of 20 mm.
   A What is the electrostatic force between the spheres?
   B The two spheres are touched and then separated by a distance of $60\mathrm{mm}$. What are the new charges on the spheres?
   C What is new electrostatic force between the spheres at this distance?
3. The electrostatic force between two charged spheres of $+3\mathrm{nC}$ and $+4\mathrm{nC}$ respectively is $0{,}04\mathrm{N}$. What is the distance between the spheres?
4. Calculate the potential difference between two parallel plates if it takes $5000\mathrm{J}$ of energy to move $25\mathrm{C}$ of charge between the plates?
5. Draw the electric field pattern lines between:
   A two equal positive point charges.
   B two equal negative point charges.
6. Calculate the electric field between the plates of a capacitor if the plates are $20\mathrm{mm}$ apart and the potential difference between the plates is $300\mathrm{V}$.
7. Calculate the electrical potential energy of a $6\mathrm{nC}$ charge that is $20\mathrm{cm}$ from a $10\mathrm{nC}$ charge.
8. What is the capacitance of a capacitor if it has a charge of $0{,}02\mathrm{C}$ on each of its plates when the potential difference between the plates is $12\mathrm{V}$?

9.

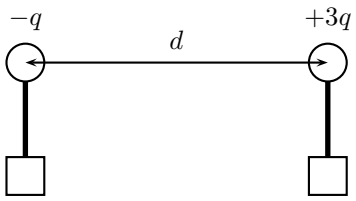

[SC 2003/11] Two small identical metal spheres, on insulated stands, carry charges -q and $+3q$ respectively. When the centres of the spheres are separated by a distance d the one exerts an electrostatic force of magnitude F on the other.

The spheres are now made to touch each other and are then brought back to the same distance d apart. What will be the magnitude of the electrostatic force which one sphere now exerts on the other?

A $\frac{1}{4}F$

B $\frac{1}{3}F$

C $\frac{1}{2}F$

D $3F$

10.

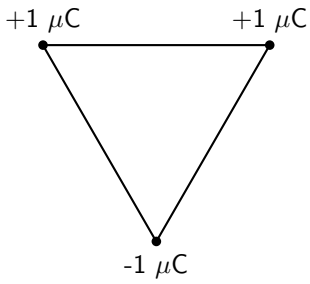

[SC 2003/11] Three point charges of magnitude $+1$ μC, $+1$ μC and -1 μC respectively are placed on the three corners of an equilateral triangle as shown.

Which vector best represents the direction of the resultant force acting on the -1 μC charge as a result of the forces exerted by the other two charges?

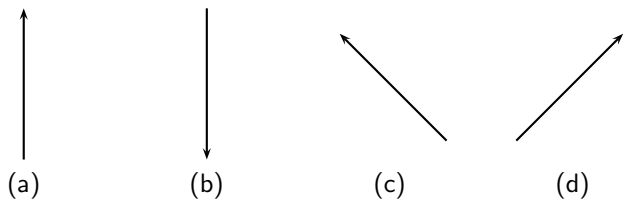

11. [IEB 2003/11 HG1 - Force Fields] **Electric Fields**

A Write a statement of Coulomb's law.

B Calculate the magnitude of the force exerted by a point charge of $+2$ nC on another point charge of -3 nC separated by a distance of 60 mm.

C Sketch the electric field between two point charges of $+2$ nC and -3 nC, respectively, placed 60 mm apart from each other.

12.

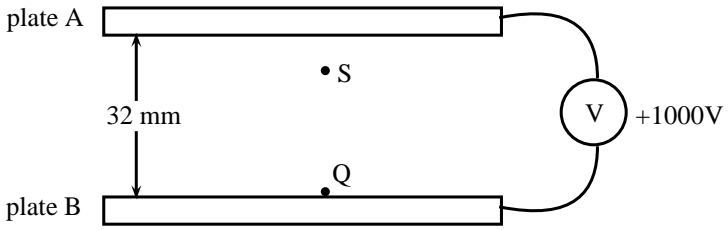

[IEB 2003/11 HG1 - Electrostatic Ping-Pong]

Two charged parallel metal plates, X and Y, separated by a distance of 60 mm, are connected to a d.c. supply of emf 2 000 V in series with a microammeter. An initially uncharged conducting sphere (a graphite-coated ping pong ball) is suspended from an insulating thread between the metal plates as shown in the diagram.

When the ping pong ball is moved to the right to touch the positive plate, it acquires a charge of +9 nC. It is then released. The ball swings to and fro between the two plates, touching each plate in turn.

A How many electrons are removed from the ball when it acquires a charge of +9 nC?

B Explain why a current is established in the circuit.

C Determine the current if the ball takes 0,25 s to swing from Y to X.

D Using the same graphite-coated ping pong ball, and the same two metal plates, give TWO ways in which this current could be increased.

E Sketch the electric field between the plates X and Y.

F How does the electric force exerted on the ball change as it moves from Y to X?

13.

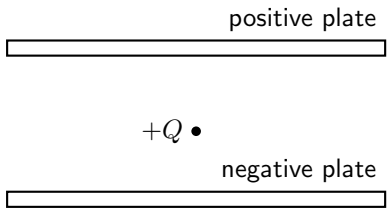

[IEB 2005/11 HG] A positive charge Q is released from rest at the centre of a uniform electric field.

How does Q move immediately after it is released?

A It accelerates uniformly.

B It moves with an increasing acceleration.

C It moves with constant speed.

D It remains at rest in its initial position.

14.

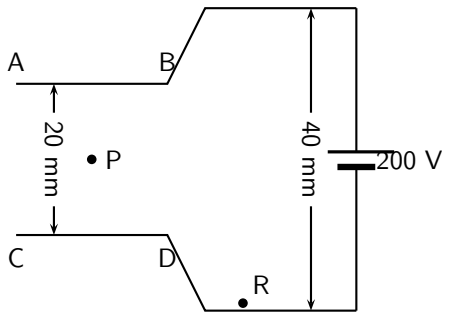

[SC 2002/03 HG1] The sketch below shows two sets of parallel plates which are connected together. A potential difference of 200 V is applied across both sets of plates. The distances between the two sets of plates are 20 mm and 40 mm respectively.

When a charged particle Q is placed at point R, it experiences a force of magnitude F. Q is now moved to point P, halfway between plates AB and CD. Q now experiences a force of magnitude ...

A $\frac{1}{2}F$

B F

C $2F$

D $4F$

15. [SC 2002/03 HG1] The electric field strength at a distance x from a point charge is E. What is the magnitude of the electric field strength at a distance $2x$ away from the point charge?

    A $\frac{1}{4}E$
    B $\frac{1}{2}E$
    C $2E$
    D $4E$

16.

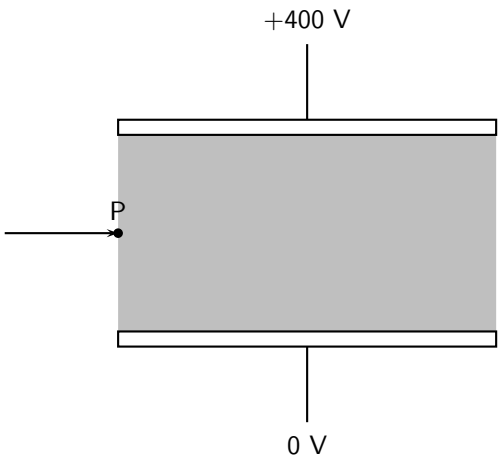

[IEB 2005/11 HG1]

    An electron (mass 9,11 $\times$ 10^{-31} kg) travels horizontally in a vacuum. It enters the shaded regions between two horizontal metal plates as shown in the diagram below.

    A potential difference of 400 V is applied across the places which are separated by 8,00 mm.
    The electric field intensity in the shaded region between the metal plates is uniform. Outside this region, it is zero.

    A Explain what is meant by the phrase **"the electric field intensity is uniform"**.
    B Copy the diagram and draw the following:
        i. The electric field between the metal plates.
        ii. An arrow showing the direction of the electrostatic force on the electron when it is at **P**.
    C Determine the magnitude of the electric field intensity between the metal plates.
    D Calculate the magnitude of the electrical force on the electron during its passage through the electric field between the plates.
    E Calculate the magnitude of the acceleration of the electron (due to the electrical force on it) during its passage through the electric field between the plates.
    F After the electron has passed through the electric field between these plates, it collides with phosphorescent paint on a TV screen and this causes the paint to glow. What energy transfer takes place during this collision?

17. [IEB 2004/11 HG1] A positively-charged particle is placed in a uniform electric field. Which of the following pairs of statements correctly describes the potential energy of the charge, and the force which the charge experiences in this field?

    Potential energy — Force

    A Greatest near the negative plate — Same everywhere in the field
    B Greatest near the negative plate — Greatest near the positive and negative plates
    C Greatest near the positive plate — Greatest near the positive and negative plates

D Greatest near the positive plate — Same everywhere in the field

18. [IEB 2004/11 HG1 - TV Tube]

A speck of dust is attracted to a TV screen. The screen is negatively charged, because this is where the electron beam strikes it. The speck of dust is neutral.

A What is the name of the electrostatic process which causes dust to be attracted to a TV screen?

B Explain why a neutral speck of dust is attracted to the negatively-charged TV screen?

C Inside the TV tube, electrons are accelerated through a uniform electric field. Determine the magnitude of the electric force exerted on an electron when it accelerates through a potential difference of 2 000 V over a distance of 50 mm.

D How much kinetic energy (in J) does one electron gain while it accelerates over this distance?

E The TV tube has a power rating of 300 W. Estimate the maximum number of electrons striking the screen per second.

19. [IEB 2003/11 HG1] A point charge is held stationary between two charged parallel plates that are separated by a distance d. The point charge experiences an electrical force F due to the electric field E between the parallel plates.
What is the electrical force on the point charge when the plate separation is increased to 2d?

A $\frac{1}{4}$ F

B $\frac{1}{2}$ F

C 2 F

D 4 F

20.

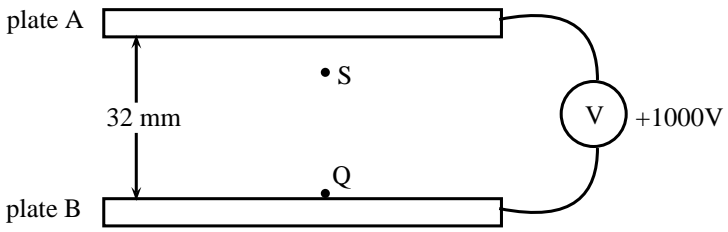

[IEB 2001/11 HG1] - **Parallel Plates**
A distance of 32 mm separates the horizontal parallel plates A and B.
B is at a potential of +1 000 V.

A Draw a sketch to show the electric field lines between the plates A and B.

B Calculate the magnitude of the electric field intensity (strength) between the plates.
A tiny charged particle is stationary at S, 8 mm below plate A that is at zero electrical potential. It has a charge of 3,2 $\times$ 10^{-12} C.

C State whether the charge on this particle is positive or negative.

D Calculate the force due to the electric field on the charge.

E Determine the mass of the charged particle.
The charge is now moved from S to Q.

F What is the magnitude of the force exerted by the electric field on the charge at Q?

G Calculate the work done when the particle is moved from S to Q.

Appendix A

GNU Free Documentation License

Version 1.2, November 2002
Copyright © 2000,2001,2002 Free Software Foundation, Inc.
59 Temple Place, Suite 330, Boston, MA 02111-1307 USA
Everyone is permitted to copy and distribute verbatim copies of this license document, but changing it is not allowed.

PREAMBLE

The purpose of this License is to make a manual, textbook, or other functional and useful document "free" in the sense of freedom: to assure everyone the effective freedom to copy and redistribute it, with or without modifying it, either commercially or non-commercially. Secondarily, this License preserves for the author and publisher a way to get credit for their work, while not being considered responsible for modifications made by others.

This License is a kind of "copyleft", which means that derivative works of the document must themselves be free in the same sense. It complements the GNU General Public License, which is a copyleft license designed for free software.

We have designed this License in order to use it for manuals for free software, because free software needs free documentation: a free program should come with manuals providing the same freedoms that the software does. But this License is not limited to software manuals; it can be used for any textual work, regardless of subject matter or whether it is published as a printed book. We recommend this License principally for works whose purpose is instruction or reference.

APPLICABILITY AND DEFINITIONS

This License applies to any manual or other work, in any medium, that contains a notice placed by the copyright holder saying it can be distributed under the terms of this License. Such a notice grants a world-wide, royalty-free license, unlimited in duration, to use that work under the conditions stated herein. The "Document", below, refers to any such manual or work. Any member of the public is a licensee, and is addressed as "you". You accept the license if you copy, modify or distribute the work in a way requiring permission under copyright law.

A "Modified Version" of the Document means any work containing the Document or a portion of it, either copied verbatim, or with modifications and/or translated into another language.

A "Secondary Section" is a named appendix or a front-matter section of the Document that deals exclusively with the relationship of the publishers or authors of the Document to the Document's overall subject (or to related matters) and contains nothing that could fall directly within that overall subject. (Thus, if the Document is in part a textbook of mathematics, a

Secondary Section may not explain any mathematics.) The relationship could be a matter of historical connection with the subject or with related matters, or of legal, commercial, philosophical, ethical or political position regarding them.

The "Invariant Sections" are certain Secondary Sections whose titles are designated, as being those of Invariant Sections, in the notice that says that the Document is released under this License. If a section does not fit the above definition of Secondary then it is not allowed to be designated as Invariant. The Document may contain zero Invariant Sections. If the Document does not identify any Invariant Sections then there are none.

The "Cover Texts" are certain short passages of text that are listed, as Front-Cover Texts or Back-Cover Texts, in the notice that says that the Document is released under this License. A Front-Cover Text may be at most 5 words, and a Back-Cover Text may be at most 25 words.

A "Transparent" copy of the Document means a machine-readable copy, represented in a format whose specification is available to the general public, that is suitable for revising the document straightforwardly with generic text editors or (for images composed of pixels) generic paint programs or (for drawings) some widely available drawing editor, and that is suitable for input to text formatters or for automatic translation to a variety of formats suitable for input to text formatters. A copy made in an otherwise Transparent file format whose markup, or absence of markup, has been arranged to thwart or discourage subsequent modification by readers is not Transparent. An image format is not Transparent if used for any substantial amount of text. A copy that is not "Transparent" is called "Opaque".

Examples of suitable formats for Transparent copies include plain ASCII without markup, Texinfo input format, LaTeX input format, SGML or XML using a publicly available DTD and standard-conforming simple HTML, PostScript or PDF designed for human modification. Examples of transparent image formats include PNG, XCF and JPG. Opaque formats include proprietary formats that can be read and edited only by proprietary word processors, SGML or XML for which the DTD and/or processing tools are not generally available, and the machine-generated HTML, PostScript or PDF produced by some word processors for output purposes only.

The "Title Page" means, for a printed book, the title page itself, plus such following pages as are needed to hold, legibly, the material this License requires to appear in the title page. For works in formats which do not have any title page as such, "Title Page" means the text near the most prominent appearance of the work's title, preceding the beginning of the body of the text.

A section "Entitled XYZ" means a named subunit of the Document whose title either is precisely XYZ or contains XYZ in parentheses following text that translates XYZ in another language. (Here XYZ stands for a specific section name mentioned below, such as "Acknowledgements", "Dedications", "Endorsements", or "History".) To "Preserve the Title" of such a section when you modify the Document means that it remains a section "Entitled XYZ" according to this definition.

The Document may include Warranty Disclaimers next to the notice which states that this License applies to the Document. These Warranty Disclaimers are considered to be included by reference in this License, but only as regards disclaiming warranties: any other implication that these Warranty Disclaimers may have is void and has no effect on the meaning of this License.

VERBATIM COPYING

You may copy and distribute the Document in any medium, either commercially or non-commercially, provided that this License, the copyright notices, and the license notice saying this License applies to the Document are reproduced in all copies, and that you add no other conditions whatsoever to those of this License. You may not use technical measures to obstruct or control the reading or further copying of the copies you make or distribute. However, you may accept compensation in exchange for copies. If you distribute a large enough number of copies you must also follow the conditions in section A.

You may also lend copies, under the same conditions stated above, and you may publicly display copies.

COPYING IN QUANTITY

If you publish printed copies (or copies in media that commonly have printed covers) of the Document, numbering more than 100, and the Document's license notice requires Cover Texts, you must enclose the copies in covers that carry, clearly and legibly, all these Cover Texts: Front-Cover Texts on the front cover, and Back-Cover Texts on the back cover. Both covers must also clearly and legibly identify you as the publisher of these copies. The front cover must present the full title with all words of the title equally prominent and visible. You may add other material on the covers in addition. Copying with changes limited to the covers, as long as they preserve the title of the Document and satisfy these conditions, can be treated as verbatim copying in other respects.

If the required texts for either cover are too voluminous to fit legibly, you should put the first ones listed (as many as fit reasonably) on the actual cover, and continue the rest onto adjacent pages.

If you publish or distribute Opaque copies of the Document numbering more than 100, you must either include a machine-readable Transparent copy along with each Opaque copy, or state in or with each Opaque copy a computer-network location from which the general network-using public has access to download using public-standard network protocols a complete Transparent copy of the Document, free of added material. If you use the latter option, you must take reasonably prudent steps, when you begin distribution of Opaque copies in quantity, to ensure that this Transparent copy will remain thus accessible at the stated location until at least one year after the last time you distribute an Opaque copy (directly or through your agents or retailers) of that edition to the public.

It is requested, but not required, that you contact the authors of the Document well before redistributing any large number of copies, to give them a chance to provide you with an updated version of the Document.

MODIFICATIONS

You may copy and distribute a Modified Version of the Document under the conditions of sections A and A above, provided that you release the Modified Version under precisely this License, with the Modified Version filling the role of the Document, thus licensing distribution and modification of the Modified Version to whoever possesses a copy of it. In addition, you must do these things in the Modified Version:

1. Use in the Title Page (and on the covers, if any) a title distinct from that of the Document, and from those of previous versions (which should, if there were any, be listed in the History section of the Document). You may use the same title as a previous version if the original publisher of that version gives permission.
2. List on the Title Page, as authors, one or more persons or entities responsible for authorship of the modifications in the Modified Version, together with at least five of the principal authors of the Document (all of its principal authors, if it has fewer than five), unless they release you from this requirement.
3. State on the Title page the name of the publisher of the Modified Version, as the publisher.
4. Preserve all the copyright notices of the Document.
5. Add an appropriate copyright notice for your modifications adjacent to the other copyright notices.

6. Include, immediately after the copyright notices, a license notice giving the public permission to use the Modified Version under the terms of this License, in the form shown in the Addendum below.
7. Preserve in that license notice the full lists of Invariant Sections and required Cover Texts given in the Document's license notice.
8. Include an unaltered copy of this License.
9. Preserve the section Entitled "History", Preserve its Title, and add to it an item stating at least the title, year, new authors, and publisher of the Modified Version as given on the Title Page. If there is no section Entitled "History" in the Document, create one stating the title, year, authors, and publisher of the Document as given on its Title Page, then add an item describing the Modified Version as stated in the previous sentence.
10. Preserve the network location, if any, given in the Document for public access to a Transparent copy of the Document, and likewise the network locations given in the Document for previous versions it was based on. These may be placed in the "History" section. You may omit a network location for a work that was published at least four years before the Document itself, or if the original publisher of the version it refers to gives permission.
11. For any section Entitled "Acknowledgements" or "Dedications", Preserve the Title of the section, and preserve in the section all the substance and tone of each of the contributor acknowledgements and/or dedications given therein.
12. Preserve all the Invariant Sections of the Document, unaltered in their text and in their titles. Section numbers or the equivalent are not considered part of the section titles.
13. Delete any section Entitled "Endorsements". Such a section may not be included in the Modified Version.
14. Do not re-title any existing section to be Entitled "Endorsements" or to conflict in title with any Invariant Section.
15. Preserve any Warranty Disclaimers.

If the Modified Version includes new front-matter sections or appendices that qualify as Secondary Sections and contain no material copied from the Document, you may at your option designate some or all of these sections as invariant. To do this, add their titles to the list of Invariant Sections in the Modified Version's license notice. These titles must be distinct from any other section titles.

You may add a section Entitled "Endorsements", provided it contains nothing but endorsements of your Modified Version by various parties–for example, statements of peer review or that the text has been approved by an organisation as the authoritative definition of a standard.

You may add a passage of up to five words as a Front-Cover Text, and a passage of up to 25 words as a Back-Cover Text, to the end of the list of Cover Texts in the Modified Version. Only one passage of Front-Cover Text and one of Back-Cover Text may be added by (or through arrangements made by) any one entity. If the Document already includes a cover text for the same cover, previously added by you or by arrangement made by the same entity you are acting on behalf of, you may not add another; but you may replace the old one, on explicit permission from the previous publisher that added the old one.

The author(s) and publisher(s) of the Document do not by this License give permission to use their names for publicity for or to assert or imply endorsement of any Modified Version.

COMBINING DOCUMENTS

You may combine the Document with other documents released under this License, under the terms defined in section A above for modified versions, provided that you include in the

combination all of the Invariant Sections of all of the original documents, unmodified, and list them all as Invariant Sections of your combined work in its license notice, and that you preserve all their Warranty Disclaimers.

The combined work need only contain one copy of this License, and multiple identical Invariant Sections may be replaced with a single copy. If there are multiple Invariant Sections with the same name but different contents, make the title of each such section unique by adding at the end of it, in parentheses, the name of the original author or publisher of that section if known, or else a unique number. Make the same adjustment to the section titles in the list of Invariant Sections in the license notice of the combined work.

In the combination, you must combine any sections Entitled "History" in the various original documents, forming one section Entitled "History"; likewise combine any sections Entitled "Acknowledgements", and any sections Entitled "Dedications". You must delete all sections Entitled "Endorsements".

COLLECTIONS OF DOCUMENTS

You may make a collection consisting of the Document and other documents released under this License, and replace the individual copies of this License in the various documents with a single copy that is included in the collection, provided that you follow the rules of this License for verbatim copying of each of the documents in all other respects.

You may extract a single document from such a collection, and distribute it individually under this License, provided you insert a copy of this License into the extracted document, and follow this License in all other respects regarding verbatim copying of that document.

AGGREGATION WITH INDEPENDENT WORKS

A compilation of the Document or its derivatives with other separate and independent documents or works, in or on a volume of a storage or distribution medium, is called an "aggregate" if the copyright resulting from the compilation is not used to limit the legal rights of the compilation's users beyond what the individual works permit. When the Document is included an aggregate, this License does not apply to the other works in the aggregate which are not themselves derivative works of the Document.

If the Cover Text requirement of section A is applicable to these copies of the Document, then if the Document is less than one half of the entire aggregate, the Document's Cover Texts may be placed on covers that bracket the Document within the aggregate, or the electronic equivalent of covers if the Document is in electronic form. Otherwise they must appear on printed covers that bracket the whole aggregate.

TRANSLATION

Translation is considered a kind of modification, so you may distribute translations of the Document under the terms of section A. Replacing Invariant Sections with translations requires special permission from their copyright holders, but you may include translations of some or all Invariant Sections in addition to the original versions of these Invariant Sections. You may include a translation of this License, and all the license notices in the Document, and any Warranty Disclaimers, provided that you also include the original English version of this License and the original versions of those notices and disclaimers. In case of a disagreement between the translation and the original version of this License or a notice or disclaimer, the original version will prevail.

If a section in the Document is Entitled "Acknowledgements", "Dedications", or "History", the requirement (section A) to Preserve its Title (section A) will typically require changing the

actual title.

TERMINATION

You may not copy, modify, sub-license, or distribute the Document except as expressly provided for under this License. Any other attempt to copy, modify, sub-license or distribute the Document is void, and will automatically terminate your rights under this License. However, parties who have received copies, or rights, from you under this License will not have their licenses terminated so long as such parties remain in full compliance.

FUTURE REVISIONS OF THIS LICENSE

The Free Software Foundation may publish new, revised versions of the GNU Free Documentation License from time to time. Such new versions will be similar in spirit to the present version, but may differ in detail to address new problems or concerns. See http://www.gnu.org/copyleft/.

Each version of the License is given a distinguishing version number. If the Document specifies that a particular numbered version of this License "or any later version" applies to it, you have the option of following the terms and conditions either of that specified version or of any later version that has been published (not as a draft) by the Free Software Foundation. If the Document does not specify a version number of this License, you may choose any version ever published (not as a draft) by the Free Software Foundation.

ADDENDUM: How to use this License for your documents

To use this License in a document you have written, include a copy of the License in the document and put the following copyright and license notices just after the title page:

> Copyright © YEAR YOUR NAME. Permission is granted to copy, distribute and/or modify this document under the terms of the GNU Free Documentation License, Version 1.2 or any later version published by the Free Software Foundation; with no Invariant Sections, no Front-Cover Texts, and no Back-Cover Texts. A copy of the license is included in the section entitled "GNU Free Documentation License".

If you have Invariant Sections, Front-Cover Texts and Back-Cover Texts, replace the "with...Texts." line with this:

with the Invariant Sections being LIST THEIR TITLES, with the Front-Cover Texts being LIST, and with the Back-Cover Texts being LIST.

If you have Invariant Sections without Cover Texts, or some other combination of the three, merge those two alternatives to suit the situation.

If your document contains nontrivial examples of program code, we recommend releasing these examples in parallel under your choice of free software license, such as the GNU General Public License, to permit their use in free software.